Count faces, edges and vertices on 3D shapes.

3D Shape Properties Table

Look carefully at the properties of these 3D shapes. Write your results in the table.

3D Shape	Number of Straight Edges	Number of Curved Edges	Number of Vertices	Number of Faces	
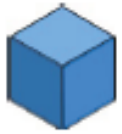 Cube					
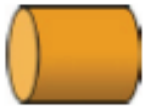 Cylinder					
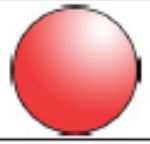 Sphere					
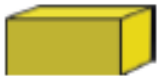 Cuboid					
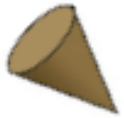 Cone					
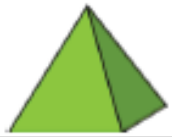 Square-Based Pyramid					